4	
5	
6	
7	
8	
9	

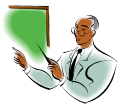

Compte les collections et trouve le nombre correspondant.

5

	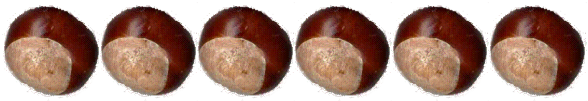	4
	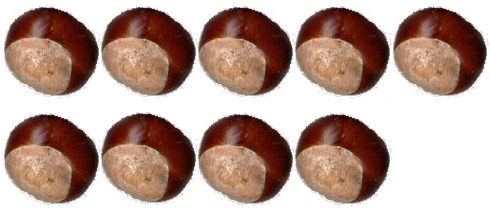	5
	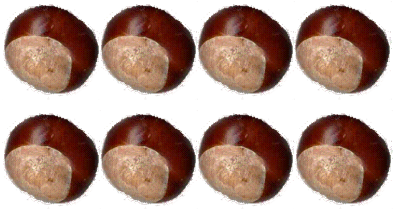	6
	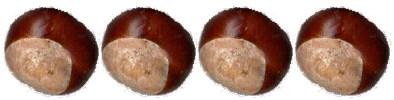	7
	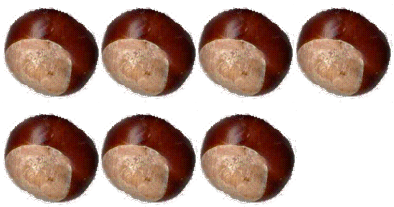	8
	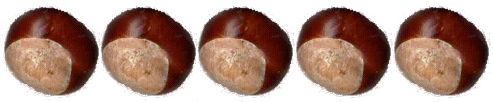	9